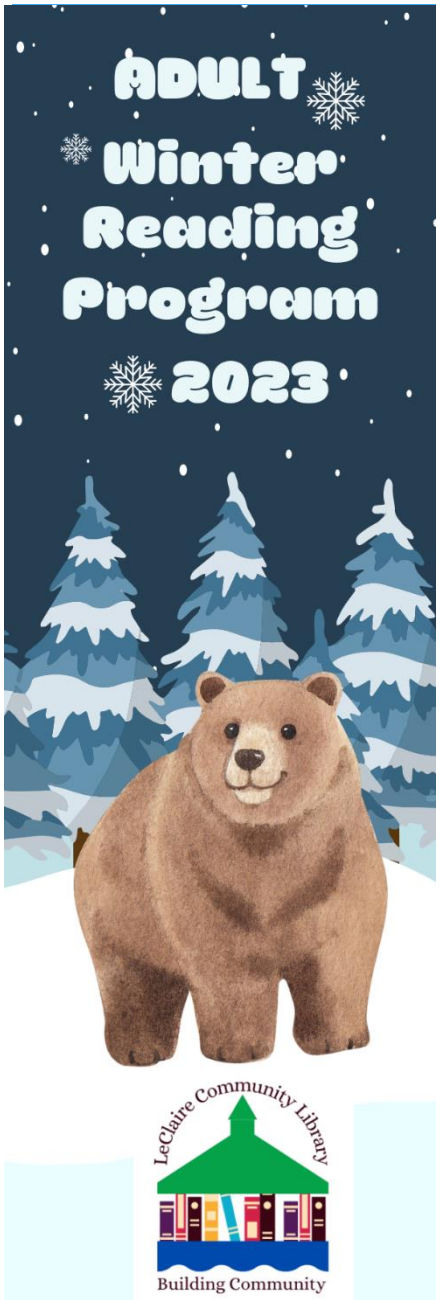


Ends Feb 17

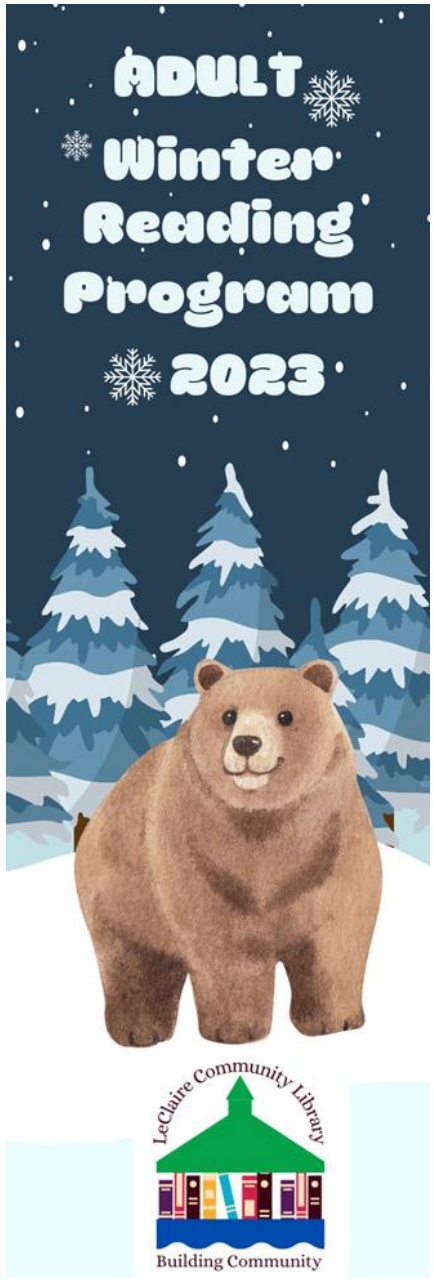


Ends Feb 17

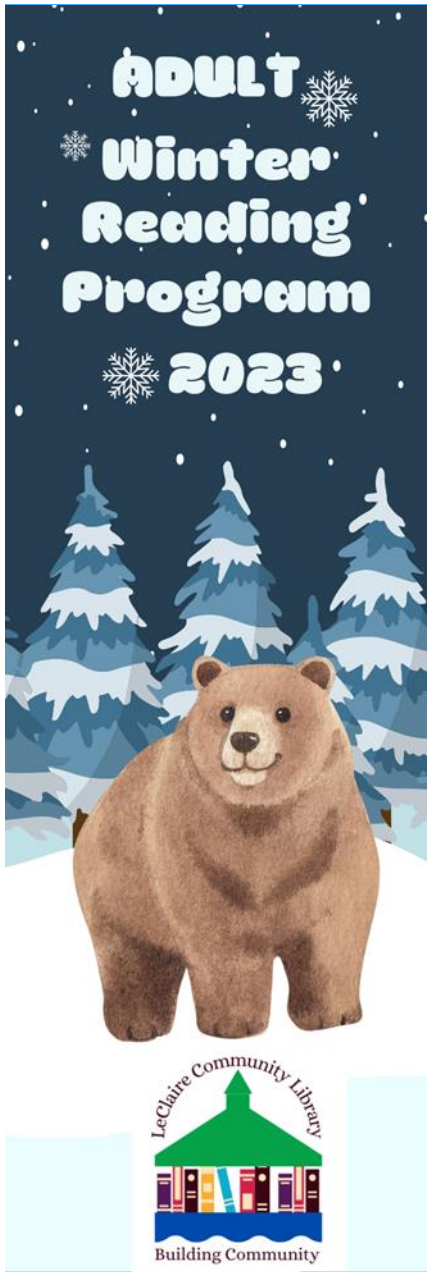


Ends Feb 17

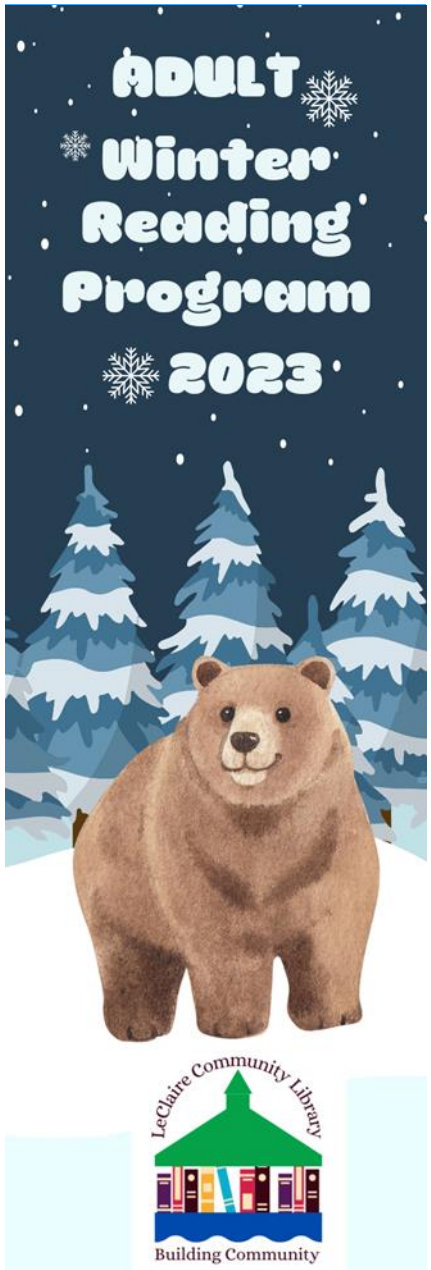


Ends Feb 17

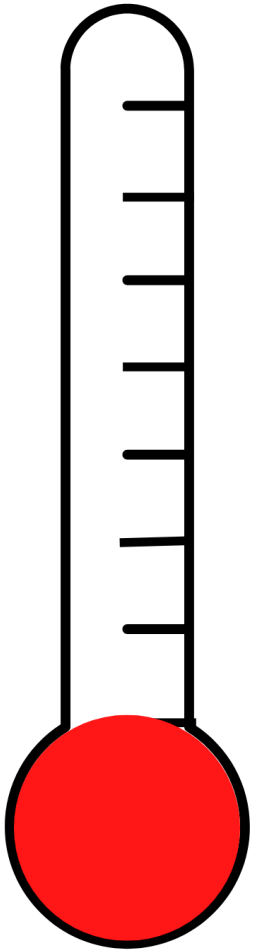

**Fill the thermometer**
**30 minutes for each line =**
**4 hours**

**Name**_____

**Phone**_____

Ends Feb 17

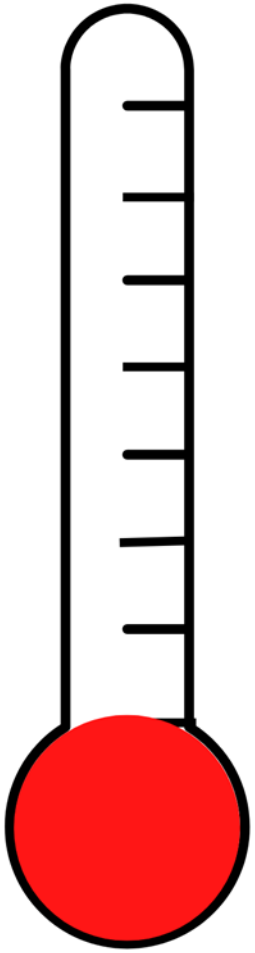

**Fill the thermometer**
**30 minutes for each line =**
**4 hours**

**Name**_____

**Phone**_____

Ends Feb 17

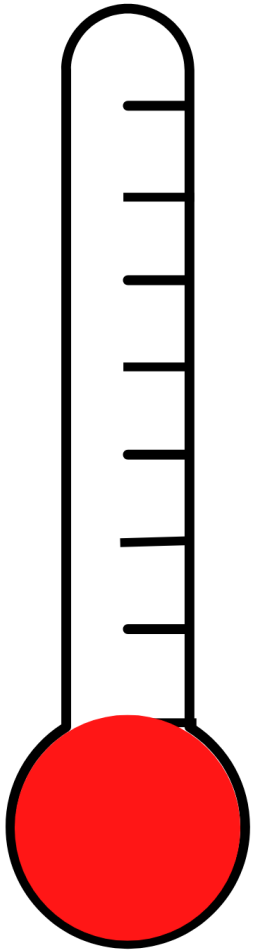

**Fill the thermometer**
**30 minutes for each line =**
**4 hours**

**Name**_____

**Phone**_____

Ends Feb 17

**Fill the thermometer**

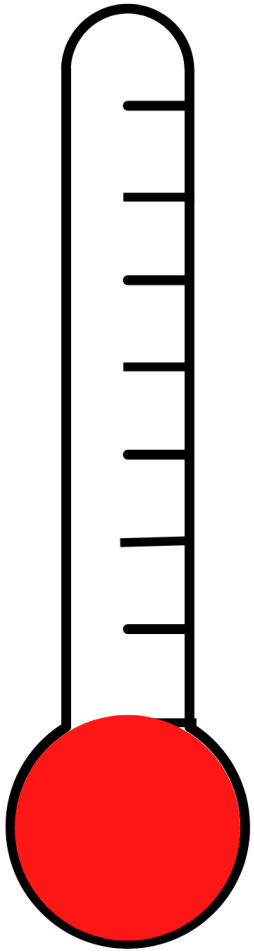

**30 minutes for each line =**
**4 hours**

**Name**_____

**Phone**_____

Ends Feb 17