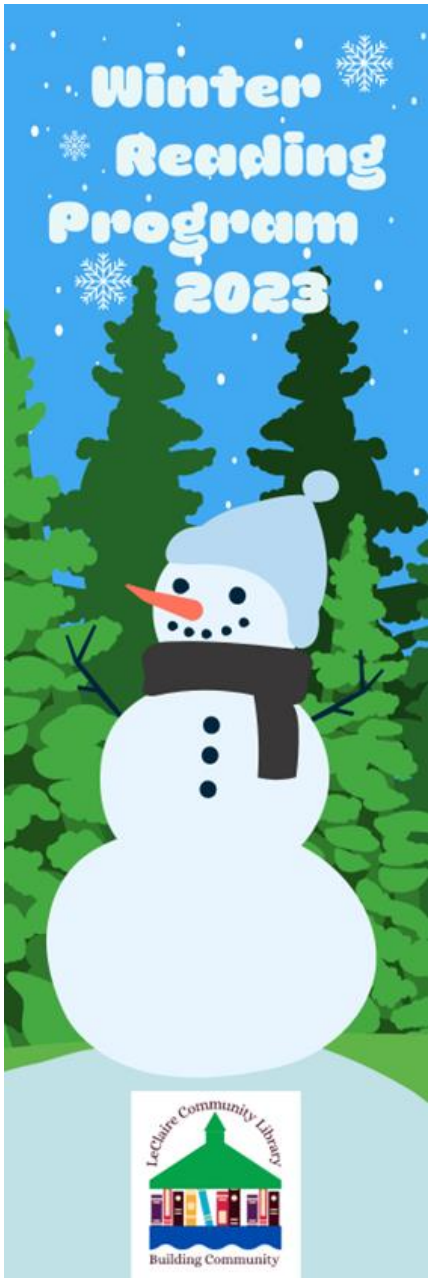


Ends Feb 17

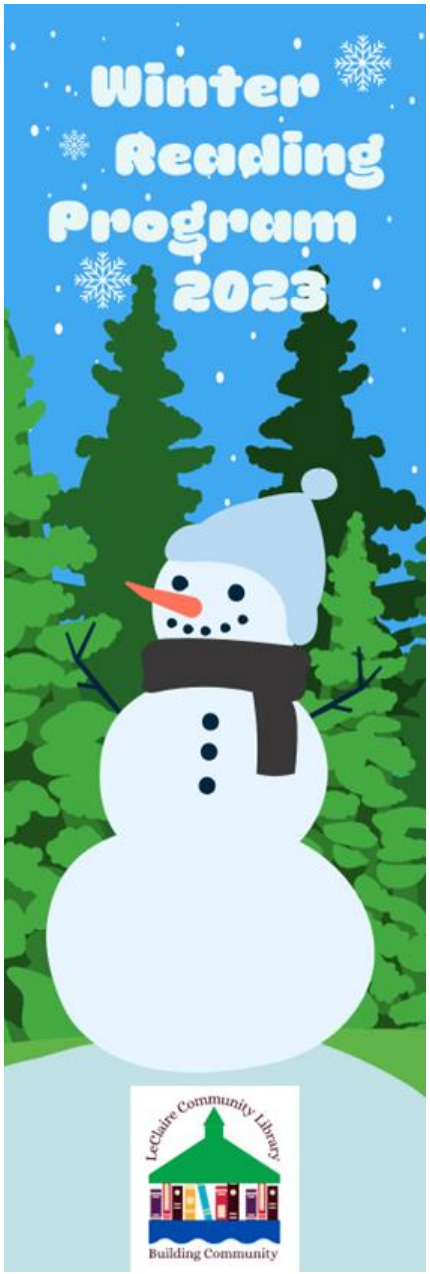


Ends Feb 17

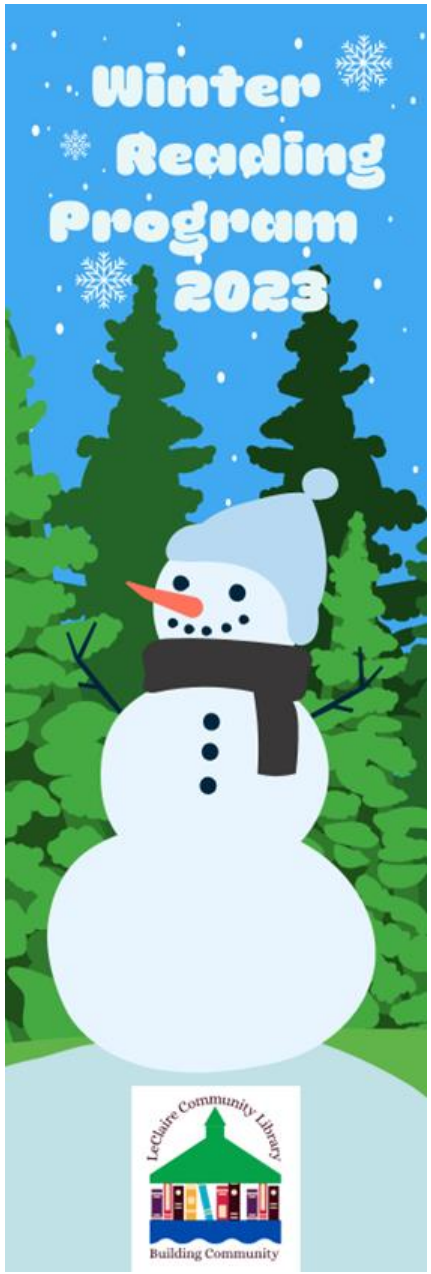


Ends Feb 17

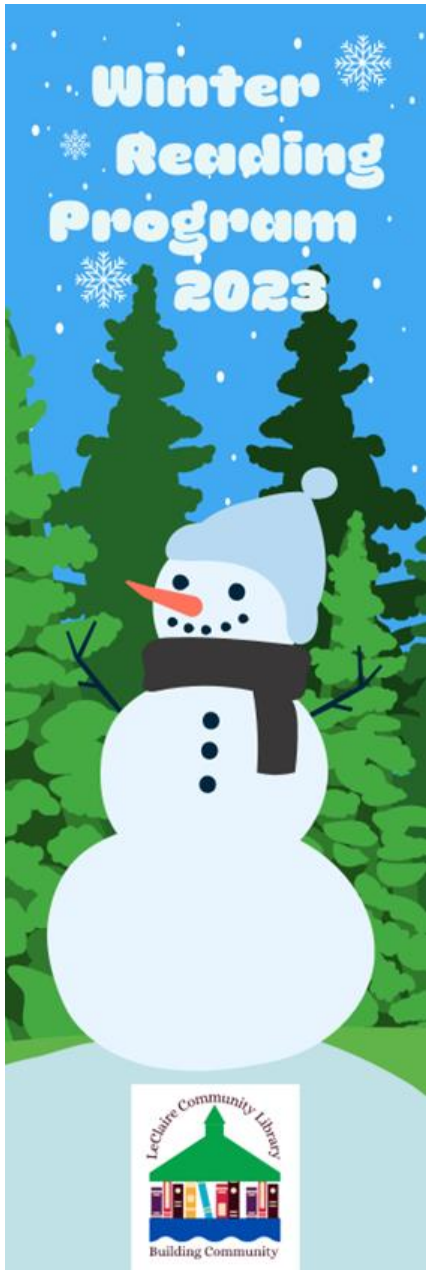


Ends Feb 17

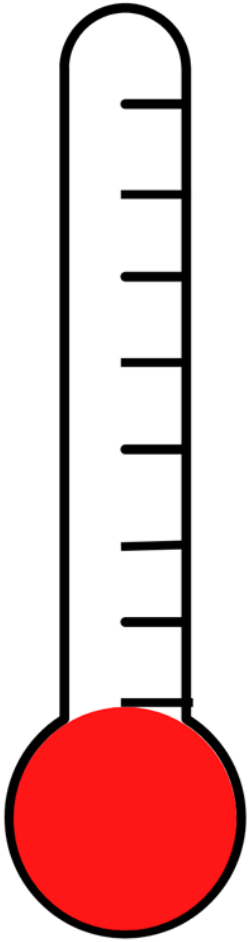

**Fill the thermometer**
**15 minutes for each line =**
**120 minutes**

**Name**_____

**Phone**_____

Ends Feb 17

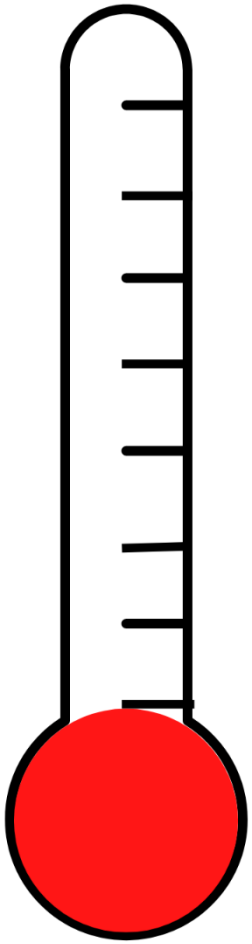

**Fill the thermometer**
**15 minutes for each line =**
**120 minutes**

**Name**_____

**Phone**_____

Ends Feb 17

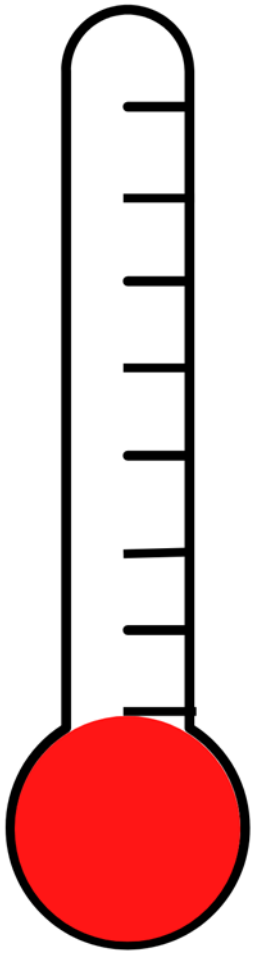

**Fill the thermometer**
**15 minutes for each line =**
**120 minutes**

**Name**_____

**Phone**_____

Ends Feb 17

**Fill the thermometer**

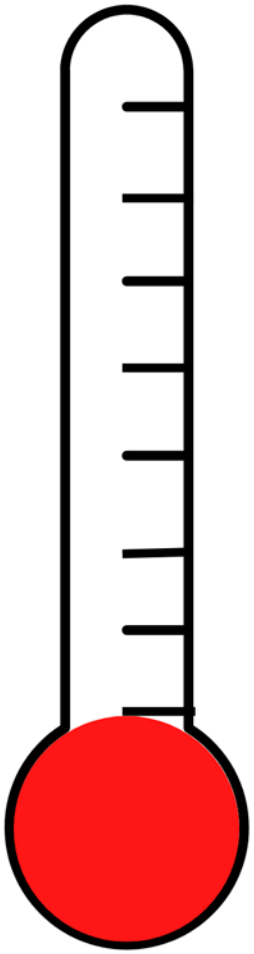

**15 minutes for each line =**
**120 minutes**

**Name**_____

**Phone**_____

Ends Feb 17